DISCOVERY NATIONAL EXAMINATIONS
STANDARD SEVEN-YEAR 2021
SOCIAL STUDIES & C.R.E

001

Time : 2 hours 15 minutes

KIMO AREA

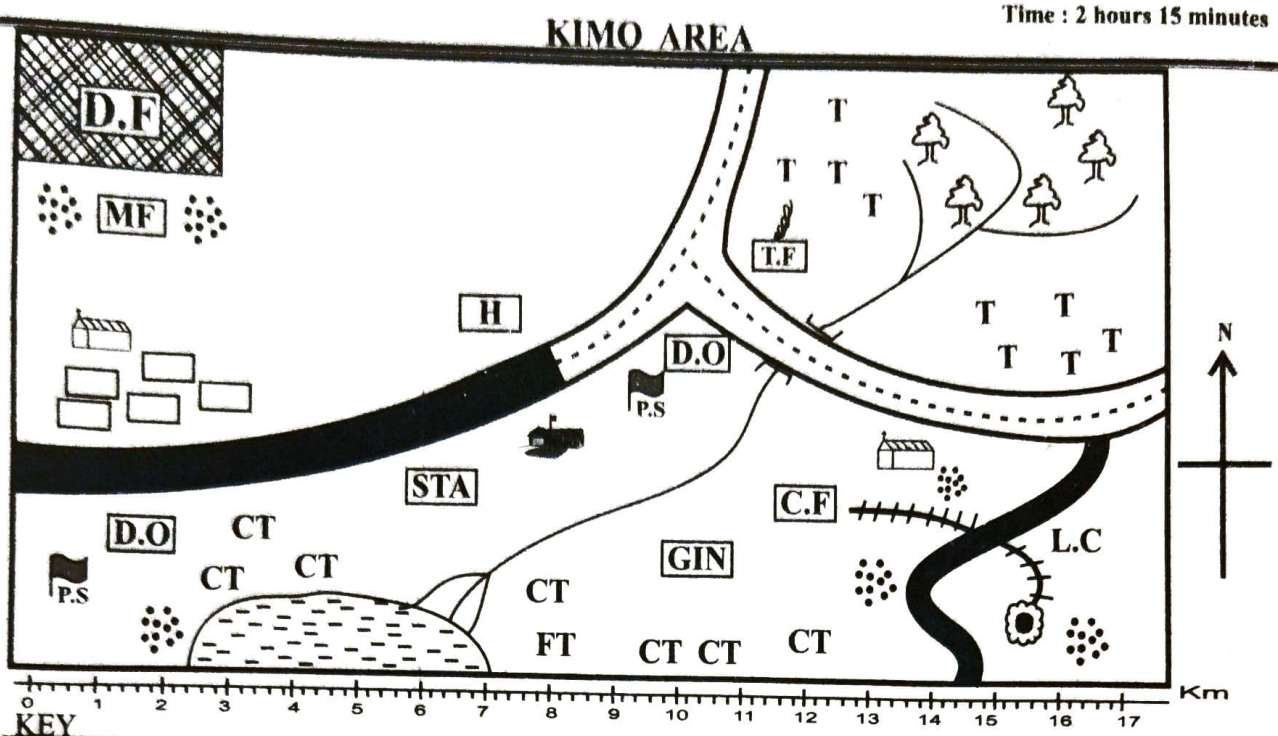

KEY

	Forest	CT	Cotton	DO	District officer
TT	Tea	GIN	Ginnery		Settlements
	River & Bridge		Quarry	P.S	Police station
FT	Fish traps	CF	Cement Factory	STA	Stadium
D.F	Dairy farm		Tarmac road		School
M.F	Milk factory		Murram road	H	Hospital
T.F	Tea factory		SDA church		Permanent buildings

Study the map of Kimo area above and use it to answer questions 1 to 7.

1. The settlement pattern in Kimo area is known as;
   A. nucleated B. linear
   C. dispersed D. clustered
2. Milk factory, tea factory and ginnery found in the map are examples of;
   A. manufacturing industries
   B. processing industries
   C. service industries
   D. secondary industries
3. People in Kimo area worship on;
   A. Saturday B. Sunday
   C. Friday D. Thursday
4. Kimo area is likely to be a;
   A. District B. Division
   C. County D. Location
5. What do we call the feature formed by the river as it enters the mouth?
   A. Confluence B. Tributary
   C. Delta D. Estuary
6. Which one of the following economic activities is **not** carried out in Kimo area?
   A. Fishing B. Lumbering
   C. Trading D. Crop farming
7. Kimo area slopes towards;
   A. North East B. South East
   C. North West D. South West
8. The following lakes are found on the floor of the Rift valley **except**;
   A. L. Natron B. L. Naivasha
   C. L. Eyasi D. L. Kyoga
9. During the pre-colonial period, the Ameru were ruled by;
   A. council of elders B. kings
   C. chief D. concensus

10. Which one of the following is the **main** reason why cultural artefacts should be preserved?
A. They are made using modern technology
B. They are more durable than modern things
C. They help us in reminding us about our culture
D. They were made a long time ago

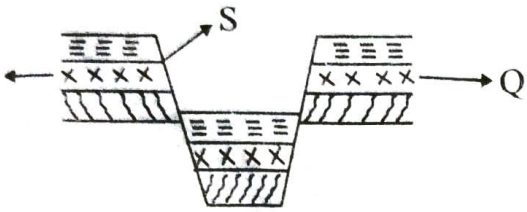

Use the diagram below to answer questions 11 and 12.

11. The above diagram shows the formation of;
A. Block mountain
B. Rift valley
C. Corrie lakes
D. Fold mountains
12. Name the part marked **S**;
A. ridges B. ranges
C. escarpment D. inselberg
13. The following skills were taught to children in the past. Which one was taught through apprenticeship?
A. Ironsmelting
B. Collecting firewood
C. Herding animals
D. Fetching water
14. Which country below is **correctly** matched with its capital city?
A. Djibout - Asmara
B. Uganda - Kampala
C. Tanzania - Dar-es-Salaam
D. South Sudan-Khartoum
15. Who among the following pairs of leaders collaborated with the Europeans?
A. Nabongo Mumia and Mekatilili
B. Kabaka Mwanga and Koitalel Arap Samoei
C. Kabaka Mutesa and Oloibon Lenana
D. Mekatilili and chief Mkwawa
16. In the Buganda kingdom, the Prime minister was known as;
A. Omulamuzi B. Katikiro
C. Bataka D. Kabaka

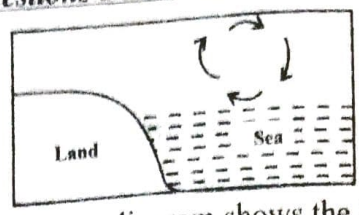

Use the diagram below to answer questions 17 and 18.

17. The above diagram shows the formation of;
A. sea breeze
B. land breeze
C. orographic rainfall
D. cyclonic rainfall
18. The following Eastern African towns are **likely** to experience the above occurrence **except**;
A. Jinja B. Mombasa
C. Addis Ababa D. Kisumu
19. Which one of the following cases represents a representative democracy?
A. Few people are chosen to make decisions
B. All individuals are involved in decision making
C. All people vote on a popular issue
D. No one is allowed to make decision on behalf of another
20. Which one of the following countries **does not** neighbour Eastern Africa?
A. South Africa B. DRC
C. Libya D. Egypt
21. The first president of Tanganyika was known as;
A. Jomo Kenyatta
B. Haile Selassie
C. John Maghufuli
D. Julius Nyerere
22. The following are uses of diatomite. Which one is **not**. It is used to make;
A. water filters
B. toothpaste
C. heat insulators
D. hospital platers
23. The **main** tourist attraction along the coast of Kenya and Tanzania is;
A. Wildlife
B. Sundy beaches
C. Historical sites
D. People's culture
24. The following are bantu communities found in Uganda. Which one is **not**?
A. Batoro B. Buganda
C. Abagusii D. Banyankole

25. Munga wants to vie for a seat as an M.C.A in his ward. Which one of the following is **not** one of the qualifications he should have?
A. Be very rich
B. Be 18 years and above
C. Be a registered voter
D. Be of sound mind

26. Which one of the following cattle breeds is **not** likely to be found in Kongwa ranch?
A. Aberdeen Angus
B. Charolais
C. Galloway
D. Freshian

27. When the river-lake Nilotes left South Sudan, they first settled at __ in Northern Uganda before moving to their present homelands?
A. Shungwaya
B. Kampala
C. Pubungu Pakwach
D. Bahrel-Gazal

28. Which one of the following countries lie wholly to the South of the equator?
A. Uganda
B. Tanzania
C. Djibouti
D. Somalia

29. European powers scrambled for colonies in Eastern Africa for all the following reasons **except**;
A. to continue with slave trade
B. to search for raw materials
C. to get a market for their finished goods
D. to get a place to settle their surplus capital

30. Which one of the following is **not** a national philosophy?
A. Harambee
B. African socialism
C. Nyayoism
D. Punguza mizigo

31. The following are members of the national assembly **except**;
A. 47 elected woman representatives
B. 12 members nominated by political parties
C. 16 women nominated by political parties
D. 1 speaker

32.

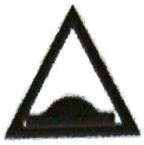

The road sign below means;

A. bumps ahead
B. road narrows
C. no entry
D. round about ahead

33. Which one of the following rivers is **not** a tributary of R. Nile?
A. R. Albara
B. Blue Nile
C. R. Omo
D. R. Sabat

34. The **main** problem facing inland fishing in L. Victoria is;
A. poor transport network
B. lack of refrigeration facilities
C. growth of water weeds
D. dispute over fishing grounds

35. Which community below did **not** settle in Tanzania after migration from the Congo Basin?
A. Wanyamwezi
B. Pokomo
C. Wasukuma
D. Waluguru

36.

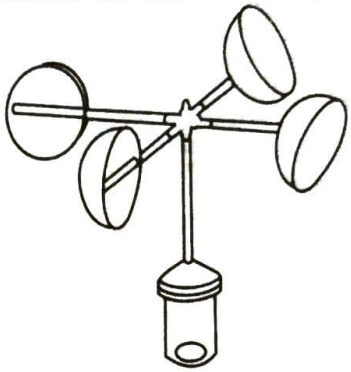

The weather instrument below is known as;

A. barometer
B. anemometer
C. windvane
D. windsock

37. Which one of the following boxes consists only of imports into Eastern Africa?

A.	B.
Motor vehicles Fertilizers Medicines	Tea Flowers Coffee
C.	**D.**
Soda ash Foot wear Flowers	Gold Copper Tea

38. Which one of the following lakes below was formed through downwarping?
A. L. Victoria
B. L. Tana
C. L. Kanyaboli
D. L. Paradise

39. The following were functions of the clans in traditional African societies. Which one is **not**?
A. Settling disputes among the members
B. Punishing the law breakers
C. Assisted members during the time of bereavement
D. Looked for marriage partners for their youth

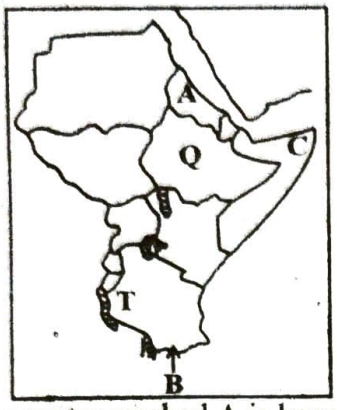

Use the map below to answer the questions that follow.

40. The country marked A is known as;
A. Sudan B. Eritrea
C. Djibouti D. South Sudan
41. People who followed route **B** during their migration are **likely** to be;
A. Nyamwezi B. Wasukuma
C. Luo D. Ngoni
42. Which one of the following reasons **best** explains why country C remains dry most times of the year?
A. Its Coastline is parallel to the winds
B. It is close to the Indian Ocean
C. It's big in size
D. It is crossed by the Equator
43. Lake T on the map is famous for the production of ___ fish.
A. tilapia B. trout
C. dagaa D. mullet
44. Which one of the following statements is **not true** about the country marked Q?
A. It was not colonized
B. It is a major producer of coffee
C. English is the National language
D. Its head of state is a prime minister
45. The following mountains were formed by faulting and uplifting **except**;
A. Mt. Ruwenzori
B. Pare mountains
C. Mau ranges
D. Mt. Ras Dashan
46. Miombo Woodland in central Tanzania is sparsely populated **mainly** because;
A. It is reserved for wildlife
B. it is extremely hot and dry
C. it is tsetsefly infested
D. it has poor roads and railway network
47. The headquarters of the Inter-Governmental Authority on Development (IGAD) are found at;
A. Djibouti B. Arusha
C. Addis Ababa D. Nairobi
48. In which year was Kenya declared a British protectorate?
A. 1920 B. 1895
C. 1905 D. 1885
49. The cheapest method of preserving food is by;
A. salting B. refrigeration
C. canning D. sun drying
50. During a general election, the person in charge of elections in a polling station is known as;
A. presiding officer
B. returning officer
C. polling clerk
D. IEBC chairman
51. In the Nyamwezi chiefdom, the person who collected taxes from traders and trespassers was known as;
A. Mkwale B. Minule
C. Mteko D. Kikoma
52. Which one of the following is **not** an importance of the constitution?
A. Promotes political instability in Kenya
B. Guarantees the rights and freedoms of citizens
C. Enables Kenyans to live in harmony
D. States how the people should be governed
53. Which one of the following National parks is **correctly** matched with the country where it is located?
A. Omo - Sudan
B. Ruaha - Uganda
C. Sibiloi - Ethiopia
D. Serengeti - Tanzania
54. The following are examples of marine fish **except**;
A. tuna B. snappers
C. dagaa D. sardines

55. The following are positive effects of colonial rule in Kenya **except**;
A. introduction of formal education
B. introduction of African native reserves
C. introduction of modern medicine
D. improvement of infrastructure

56. The following are facts about an African leader.
i) He maintained the independence of his country
ii) He abolished slavery in his country
iii) He participated in the formation of OAU
iv) He was the last emperor in his country
The leader discussed **is**;
A. Julius Nyerere
B. Haile Selassie
C. Kabaka Mutesa II
D. Jomo Kenyatta

57. Which box below consists only of the rivers that drains in the Indian ocean?

A.	B.
Nile Tana Sabaki	Tana Sabaki Wami

C.	D.
Pangani Nile Juba	Nzoia Tana Kerio

58. In Kenya, it is the duty of the ___ to maintain law and order.
A. Judiciary
B. Parliament
C. National police service
D. President

59. Which one of the following countries is **not** a member of East African Community (EAC)?
A. Ethiopia B. Rwanda
C. Kenya D. Tanzania

60. The early visitor to Eastern Africa who started cloves plantation and slave trade along the Coast is;
A. John Speke
B. Dr. David Livingstone
C. Ludwig Krapf
D. Seyyid Said

C.R.E

61. What did God do after creating the world and everything in it?
A. He rose again
B. He cursed the creation
C. He died
D. He rested

62. Esau wanted to kill his brother Jacob **mainly** because;
A. Jacob had taken his blessings
B. Jacob was loved by his mother
C. Esau hated Jacob
D. Esau wanted to take Jacob's wealth

63. The angel of death did **not** kill the Israelite firstborn males because;
A. they defended themselves
B. they were leaving Egypt that night
C. they had obeyed God's command
D. there was darkness over Egypt

64. Noah built the ark **mainly** because;
A. he wanted to save his family
B. he was instructed to do so by God
C. he was a wealthy man
D. he wanted to become famous

65. Who among the following kings of Israel was a shepherd?
A. David B. Saul
C. Solomon D. Jeroboam

66. Which one of the following is the third book in the Old testament.
A. Exodus B. Deutronomy
C. Numbers D. Leviticus

67. Who among the following was the forerunner of Jesus Christ?
A. John the baptist
B. Prophet Isaiah
C. Simon Peter
D. Angel Gabriel

68. On the Pentecost day, the disciples spoke in tongues because;
A. they were filled with the Holy spirit
B. they had come from different tribes
C. they were instructed to do so
D. they were God's chosen people

69. Who among the following prophets announced the birth of Jesus in Bethlehem?
A. Jeremiah B. Isaiah
C. Hosea D. Micah

70. Which one of the following activities in African Traditional Societies marked transition from childhood to adulthood?
A. Initiation B. Naming
C. Birth D. Marriage

71. After the death of Moses, the Israelites mourned him for ____ days.
A. 40 B. 120
C. 20 D. 30

72. From the story of David and Jonathan we learn that we should;
A. envy others
B. practice nepotism
C. betray others
D. be faithful to one another

73. Which one of the following is a gift of the Holy spirit?
A. Love
B. Peace
C. Kindness
D. Preaching and teaching

74. During famine African Traditional Communities prayed to God as their;
A. defender B. multiplier
C. protector D. provider

75. After initiation youths were expected to;
A. worship God
B. go for war
C. start a clan
D. marry or get married

76. The father of Gideon was;
A. Manoah B. Abimelech
C. Tola D. Joash

77. The parable of the prodigal son teaches about;
A. second coming of Christ
B. being ready always
C. praying always
D. repentance and forgiveness

78. Which one of the following qualities of leadership was **mainly** shown by David when he killed Goliath?
A. Courage B. Honesty
C. Faithfulness D. Humility

79. From the Apostle's creed, we learn that Jesus is;
A. a saviour B. a judge
C. our father D. our Lord

80. The two disciples of Jesus whom He met after His resurrection were on their way to;
A. Emmaus B. Jerusalem
C. Jericho D. Bethlehem

81. At Joppa, apostle Peter;
A. raised Tabitha to life
B. healed a crippled beggar
C. healed Aeneas
D. raised Lazarus to life

82. Which disciple was stoned to death because of his faith in Jesus?
A. John B. Stephen
C. Andrew D. Peter

83. Which gift was brought to Jesus by the wisemen that shows priesthood?
A. Gold B. Frankincense
C. Silver D. Myrrh

84. Which two people were filled with Holy spirit and chosen by God to design the covenant box?
A. Peter and Andrew
B. Paul and Silas
C. Bezalel and Oholiab
D. Philip and Stephen

85. Which value is **not** required when breaking bread?
A. Love B. Unity
C. Humility D. Hatred

86. The second Passover meal for the Israelites was celebrated in;
A. Egypt B. Canaan
C. Midian D. Wilderness

87. Who among the following did **not** die?
A. Moses B. Jesus
C. Elijah D. Stephen

88. What was the **main** virtue that was taught to the young people by the old people?
A. Kindness B. Joy
C. Obedience D. Wisdom

89. Why do Christians respect the churches today?
A. They are clean
B. They are sacred places
C. Many people go there
D. It is the best place to be

90. Christians should not condemn people living with HIV/AIDs in the society **mainly** because;
A. it affects the whole society
B. they should show love and compassion to them
C. it is a painful disease
D. anyone can get it