SHINYALU SOUTH CLUSTER

EVALUATION TEST TERM III -2019

SSRE STD SIX (6)

Times: 2 hrs 15 Mins

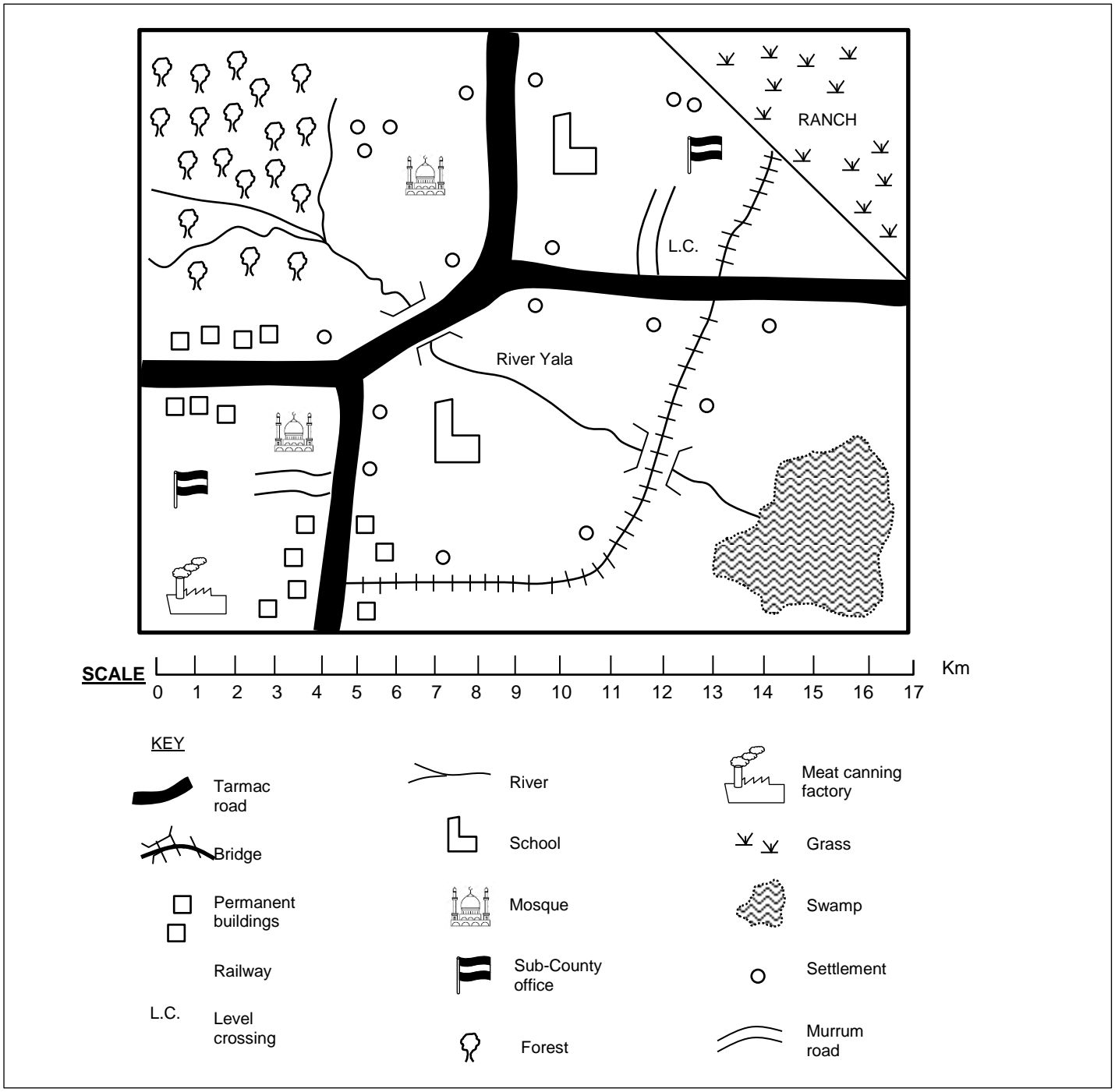

MANGOKHO AREA

1. It is true to say that MANGOKHO AREA is a _____
   A. County B. District
   C. Division D. Location
2. The administrative head of MANGOKHO AREA is the _____
   A. County Governor
   B. Deputy couty commissioner
   C. Assistant county commissioner
   D. County representative.
3. River Yala rises from _____
   A. South East B. South West

C. North East D. North West

4. The Railway line was built to Mainly transport _____
   A. Trade goods
   B. Beef animals
   C. Passangers
   D. Canned meat.
5. What do you think the constituency development fund should first think to establish in MANGOKHO AREA?
   A. A Swimming pool
   B. A disco hall
   C. A health facility
   D. Another school
6. Which of the following economic activities is practiced by residents of Mangokho Area?
   A. Crop farming
   B. Beef farming
   C. Dairy farming
   D. Lumbering
7. Majority of people who live in MANGOKHO Area are _____
   A. Christians B. Hindus
   C. Muslims D. Sikhs
8. Which one among the following shows plain Nilotes only?
   A. Marakwet, Pokot, Tugen.
   B. Turkana, Samburu, Maasai.
   C. Samburu, Kipsigis, Pokot.
   D. Njemps, Turkana, Keiyo
9. According to the Kenya constitution, the parliament is made up of ____
   A. National assembly and the senate.
   B. County assembly and the senate
   C. National assembly only
   D. National assembly and county assembly.

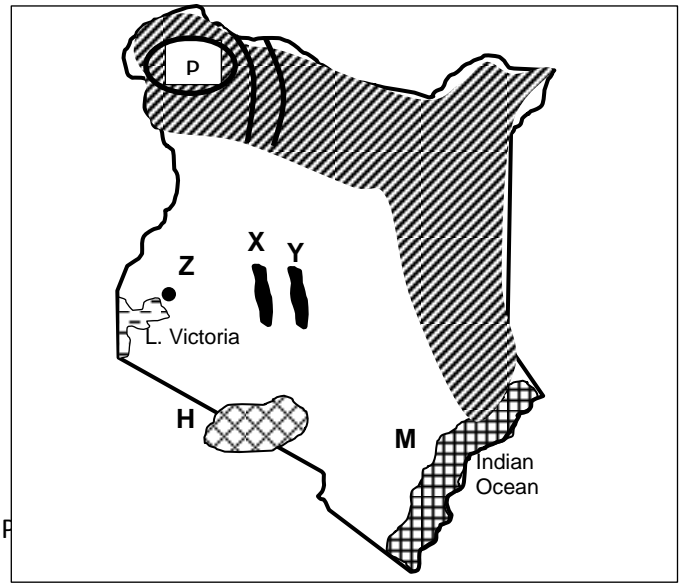

Use the map of Kenya below to answer questions 10-15.

10. The shaded part of the map of Kenya is sparsely populated due to_____.
    A. Presence of tsetse flies.
    B. Presence of wild animals.
    C. Little and unreliable rainfall.
    D. Insecurity.
11. The highlands marked X and Y are ____ and ___ respectively.
    A. Mt. Kenya, Aberdares
    B. Mau ranges, Nyandarua Ranges
    C. Nyandarua Ranges, Mau Ranges
    D. Cherangany Hills, Mau Ranges.
12. The plains marked P are called ___
    A. Loita Plains
    B. Awara Plains
    C. Bokhol Plains
    D. Lotikipi Plains
13. The community that occupies the area marked H is ____.
    A. Wapare B. Maasai
    C. Wachagga D. Akamba
14. The town marked Z started as ____
    A. An Administration centre
    B. A communication centre
    C. A fishing centre
    D. Industrial centre.
15. The vegetation commonly found in the area marked M is ___
    A. Riverine vegetation.
    B. Planted forest
    C. Mangrove forest
    D. Swamp vegetation.
16. River Athi has its source at ___
    A. Mt. Kenya B. Taita Hills
    C. Chyulu hills D. Ngong Hills
17. The equivalent of a parliament in traditional Buganda kingdom was known as _____
    A. Lukiiko B. Katikiro
    C. Omulamuzi D. Omwanika
18. The Galla who live in North Eastern part of Kenya are also called_____
    A. Oromo B. Boni
    C. Borana D. Gabbra.
19. _____ is not a basic human want.
    A. Clothing B. Shelter
    C. Food D. Vehicle
20. Which one of the following is not a modern fishing method?
    A. Use of traps
    B. Trawling
    C. Purse seining

D. Long lining

21.

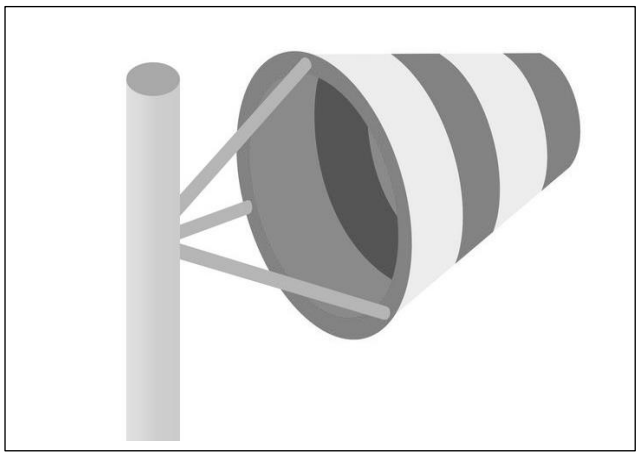

The weather instrument shown in the diagram below is used to measure ___.

A. Speed of wind
B. Amount of rainfall
C. Strength of the wind
D. Atmospheric pressure

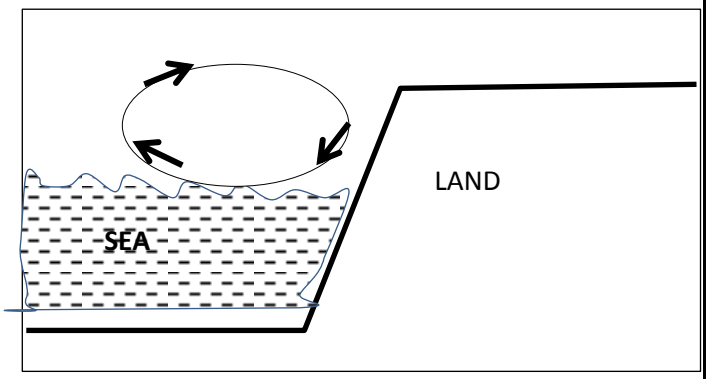

Use the diagram below to answer questions 22-23.

22. The above diagram shows ____
A. A sea breeze
B. A land breeze
C. Convectional rainfall
D. Relief rainfall

23. The above factor influencing climate is experienced mostly at __
A. Noon B. Day time
C. Midnight only D. Night

24. ____ town developed as result of industrial activities.
A. Dar es Salaam
B. Kampala
C. Thika
D. Dodoma

25. Which one of the following methods of mining is used to extract fluorspar?
A. Adit method
B. Open cast method
C. Dredging
D. Scooping

26. How many women representatives are elected to the Kenya National Assembly?
A. 290 B. 47 C. 16 D. 210

27. The population distribution in Eastern Africa is mainly influenced by _____
A. Vegetation B. Climate
C. Drainage D. Relief.

28. Which among the given crops would not be grown under irrigation?
A. Sisal B. Cotton
C. Sugarcane D. Rice

29. Which one of the following species of fish is not found in Marine fishing grounds?
A. Mackerel B. Sardine
C. Herrings D. Tilapia

30. The following are Highland Nilotes except_____
A. Tugen B. Nandi
C. Marakwet D. Njemps

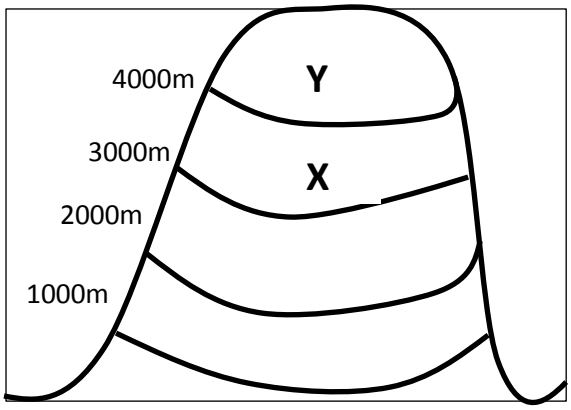

Use the diagram below to answer questions 31-32.

31. The vegetation found at the part marked X is _____
A. Bamboo B. Rain forest
C. Heath and Moorland D. Savanna

32. Which one of the following is true about the part marked Y?
A. The vegetation is rainforest
B. It has bare rocks and snow
C. It experiences high temperatures
D. It is always covered by clouds.

33. The source of River Nile is ____
A. Mediterranean sea
B. Lake Victoria
C. Lake Kyoga
D. Indian Ocean

34. Which one of the following industries is the most common in Eastern Africa?

A. Service B. Manufacturing
B. Processing D. Assembly

35. A group of people who descend from common ancestor form a ___
A. Tribe B. Clan
C. Family D. Community.

36. Which one of the following explains what a school Motto is all about?
A. To entertain the pupils
B. School's location
C. School's identity
D. School's aims and beliefs

37. Who among the following people is not a member of the extended family
A. Sister
B. Brother
C. Nephew
D. Mother

38. Tanganyika got independence on 9th December 1961 under which political party?
A. Chama cha Mapinduzi
B. Tanganyika African National Union
C. Tanganyika African Association.
D. Afro-Shirazi party.

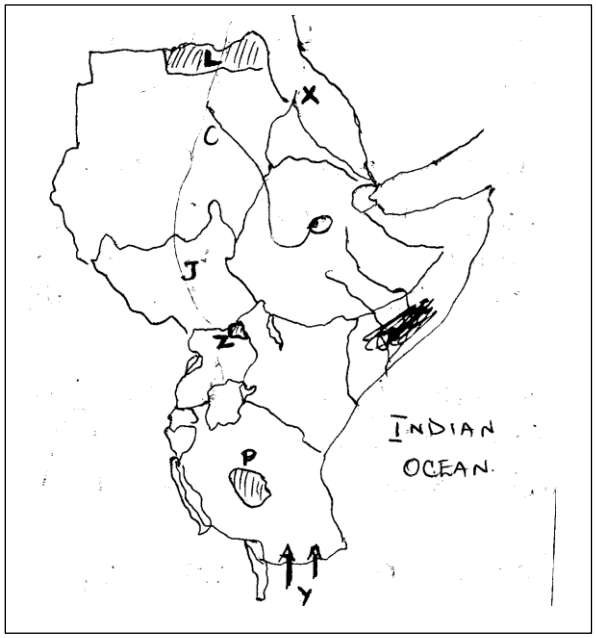

Use the diagram of Eastern Africa Provided below to answer questions 39-45.

39. The water body marked X is called
A. Mediterranean sea
B. Gulf of Aden
C. Indian Ocean
D. Red sea.

40. The community that entered Tanzania through route Y is ____
A. Makonde B. Ngoni
C. Zulu D.Nyamwezi

41. The part marked P in Tanzania is sparsely populated due to _____?
A. Military training activities.
B. Presence of tsetse flies
C. Presence of vast swamp
D. Presence of a large forest.

42. The National Park in Uganda Marked Z is known as ___
A. Kidepo Valley Game Park
B. Bwidi Game Park
C. Queen Elizabeth Game Park
D. Ugalla River Game Park

43. The following communities are found in country marked J. Which one is NOT?
A. Shilluk B. Labwor
C. Nuer D. Dinka

44. The main crop grown under irrigation in the area marked C is _
A. Sugarcane B. Rice
C. Bananas D. Cotton

45. The desert marked L is known as _
A. Ogaden desert
B. Taru desert
C. Chalbi desert
D. Nubian Desert

46. The leader of the Hehe uprising was ____
A. Chief Mkwawa
B. Kinjeketile Ngwale
C. Nyungu ya Mawe
D. Chief Fundikira

47. In Kenya, the official exercise of counting people country wide is conducted after every _____
A. 20 years B. 10 years
C. 5 years D. 35 years

48. Clay soils are also called _____
A. Alluvial soils
B. loam soils
C. Sandy soils
D. Black cotton soils

49. Below are conditions necessary for the growth of a certain crop in Eastern Africa.
(i) High temperature of between 21^0C and 26^0C
(ii) Well distributed rainfall of above 1200mm per year.
(iii) Deep fertile and well drained soils
(iv) Support for plants with fruit
(v) Protection against strong winds
The crop described above is ___
A. Sugarcane B. Maize

C. Bananas D. Sisal

50. The main tourist attraction along the coast of Kenya and Tanzania is
    A. Wildlife B. Arab Settlement
    B. Slave caves D. Sandy beaches.
51. Which one of the following is not a densely populated area in Eastern Africa?
    A. Ethiopian highlands
    B. South western Ethiopia
    C. Lake Victoria basin
    D. Kenyan highlands
52. Below is a description of a town in Tanzania.
    (i) Located to the south west of Mt. Kilimanjaro
    (ii) It is located on the slopes of Mt. Meru
    (iii) It is the headquarters of East Africa Community.
    (iv) It houses the international criminal tribunal for Rwanda genocide.
    The town described above is _____
    A. Moshi B. Dodoma
    C. Arusha D. Dar-es-salam
53. The following are problems facing sea fishing in Kenya and Tanzania except____?
    A. Inadequate capital
    B. Pollution of Marine fishing grounds
    C. Shortage of water during the dry season.
    D. Lack of enough refrigeration facilities
54. Which one of the following Eastern Africa countries does the equator pass through?
    A. Ethiopia B. Somalia
    C. South Sudan D. Tanzania
55. The smallest country in Eastern Africa is _____
    A. South Sudan B. Uganda
    C. Djibouti D. Eritrea
56. The type of fish caught by use of light at night in Lake Tanganyika is
    A. Tilapia B. Dagaa
    C. Nile perch D. Mud fish
57. The river which drains its water into Lake Turkana is ____
    A. River Juba B. River Shebelli
    C. River Awash D. River Omo
58. The leading county in production of Maize in Kenya is _____
    A. Nakuru B. Trans Nzoia
    C. Bungoma D. Busia
59. Which one of the following is not a problem facing transport in Eastern Africa?
    A. Frequent road and railway are expensive to build.
    B. Roads and railway are expensive to build
    C. Lack of goods to transport
    D. Congestion at some major seaports.
60. Which one of the following is not an electronic media?
    A. Newspapers and Magazines
    B. Television
    C. Radio
    D. Email

CRE

61. In the Garden of Eden, God gave man authority to do all the following except ___
    A. Naming the animals.
    B. Use plants and animals for food.
    C. Eat all fruits in the garden.
    D. Bring the earth under control.
62. Among the following, ___ was told to build the Ark by God.
    A. Abraham B. Lot
    C. Deborah D. Noah
63. When God called Abraham, he was living in _
    A. Ur B. Haran
    C. Canaan D. Moriah
64. Joseph's brothers sold him in Egypt because they were ___
    A. Angry B. Happy
    C. Jealous D. Poor
65._____ led the children of Israel unto the promised land – Canaan.
    A. Abraham B. Jethro
    C. Moses D. Joshua
66."I killed Naboth and took his vineyard". My name is ___
    A. Saul B. Ahab
    C. David D. Solomon
67.____ was a wise king who ruled with wisdom from God.
    A. Solomon B. David
    C. Jeroboam D. Eliah
68. The parents of Samuel were ___
    A. Zechariah and Elizabeth.
    B. Joseph and Mary.
    C. Elkanah and Hannah
    D. Isaac and Rebeccah
69. David is remembered as a great king of Israel because ___
    A. He married many wives.
    B. He built a palace for himself

C. He killed wild animals
D. He brought the ark of covenant to Jerusalem.

70. ___ visited baby Jesus in Bethlehem.
A. The Samaritans
B. The Shepherds
C. King Herod
D. The Pharisees.

71. Which one of the following shows why God gives us talents?
A. To serve God and others.
B. To enrich ourselves.
C. To discriminate against other people.
D. To boast.

72._____ is NOT away of marking new life in traditional African Society.
A. Marriage B. Baptism
C. Initiation D. Birth

73. Who of the following was stoned to death for his faith in Jesus?
A. Stephen B. Paul
C. Peter D. Nicodemus

74.During the Last Supper, Jesus washed His disciples feet as a sign of ____
A. Patience B. Courage
C. Humility D. Forgiveness.

75.Who among the following people was a tax collector?
A. John B. Zachaeus
C. James D. Peter.

76.The journey of the Israelites from Egypt to the Promised Land is found in the book of _____
A. Genesis B. Leviticus
C. Exodus D. Deuteronomy

77. 'Faith without actions is dead' These words were said by ___
A. James B. Solomon
C. Peter D. Paul

78. Who among the following are NOT persons with special needs.
A. Street families
B. Albinos
C. The aged
D. Hawkers.

79.On the day of Pentecoast, the Holy Spirit came down in form of ___
A. A cloud B. Fire
B.A dove D. Water

80.Christians celebrate the Last Supper through ___
A. Baptism
B. Wedding Ceremonies
C. Sharing meals
D. The Holy Communion.

81.____ is NOT a form of child labour.
A. Assisting parents with housework
B. Picking coffee in plantations
C. Serving as a housegirl
D. Carrying stones in a quarry.

82.Why do people work?
A. It is a punishment from God.
B. It is a way of living
C. It is God's command.
D. To avoid oversleeping.

83._____ made the wrong choice.
A. Ananias and Saphira
B. Joseph of Arimathea.
C. Ruth
D. Nicodemus

84.The BEST way to use our Leisure time is to ____
A. Watch movies
B. Read story books
C. Visit friends
D. Comfort the sick and the less fortunate.

85. Which one of the following is a gift of the Holy Spirit?
A. Goodness B. Prophecy
C. Self-control D. Gentleness

86.After Jesus healed the ten lepers, the one who went back to thank Him was _____.
A. A Jew B. A Canaanite
C. A Samaritan D. A Syrian

87.Your deskmate Jane has lost your pencil. As a Christian you should _
A. Force her to pay you.
B. Report to your parents
C. Report her to the teacher.
D. Forgive her.

88.What is prayer?
A. Talking to God and listening from Him.
B. Visiting the pastor
C. Going to church
D. Obeying instructions from our leaders.

89._____is the last book in the Bible.
A. Mathew B. Revelation
C. Luke D. Malachi

90.Jesus loved children and ____
A. Played with them
B. Gave them gifts
C. Placed His hands on them
D. Welcomed them to His meetings.