SHINYALU SOUTH CLUSTER

EVALUATION TEST TERM III - 2019

SCIENCE STD FIVE (5)

Time : 1 hr 40 Mins

1. Which type of tooth is used for grinding and chewing
   A. Molar and premolar
   B. Molar and canine
   C. Canine and incisor
   D. Incisor and premolar

2. Air is cleaned in the
   A. Nose and trachea
   B. Lungs and nose
   C. Diaphragm and nose
   D. Trachea and lung

3.

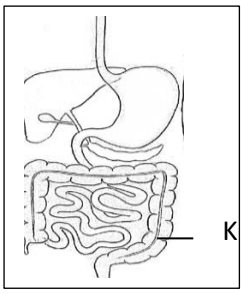

The part of digestion shown below is
   A. Oesophagus
   B. Large intestine
   C. small intestine
   D. deodenum

4. Food from the stomach moves to
   A. Oesophagus
   B. Large intestine
   C. Duodenum
   D. pancrease
5. Absorption of food takes place in the
   A. Small intestine
   B. Large intestine
   C. Stomach
   D. Mouth

6. Which sentence is true about HIV/AIDS
   A. HIV means the same as AIDS
   B. People with HIV Have AIDS
   C. HIV/AIDS has no treatment
   D. Thin people have AIDS

7. The first HIV/AIDS stages of development is
   A. Window
   B. Incubation
   C. Symptomatic
   D. Full blown

8. Medicine that remains after finishing the dose should be
   A. Given to the sick
   B. Thrown in the pit
   C. Kept for future use
   D. Taken to the end

9. HIV/AIDS spread through
   A. sex
   B. swimming
   C. playing together
   D. sharing food

10. which one is important when storing medicine
    A. stored without labelling
    B. stored in soda bottle
    C. stored away from children
    D. stored in a cold place

11. Which weather instrument measures temperature
    A. Raingauge
    B. Air thermometer
    C. Wind sock
    D. Wind vane

12. Which material is the best to use for making Rain gauge
    A. Polythene bag
    B. Sheet of metal
    C. Plastic bottle
    D. Coloured water

13. The clouds that bring rain are
    A. Cotton like
    B. high in the sky
    C. feathering
    D. dark grey

14.

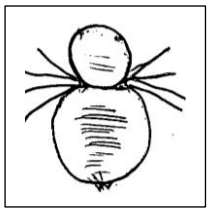

Which animal is in the same group as the one drawn

    A. Crab
    B. Spider
    C. Grasshopper
    D. Millipede

15. Which sentence is true about a bat
    A. Body covered with feather
    B. Lay eggs
    C. Vary body temperature
    D. Breath by lungs

16. Animals with backbones are called
    A. Cold blooded
    B. Vertebrates
    C. Warm blooded
    D. Invertabrates

17. Goats gives us
    A. Wool
    B. Milk
    C. Beef
    D. Eggs

18. Which characteristics is NOT for an animal
    A. Makes food
    B. Grow
    C. Die
    D. Reproduce

19. Which one is a green plant
    A. Mushroom
    B. Maize
    C. Toadstool
    D. Mould

20. Fern and mould are
    A. Green plants
    B. Non green plants
    C. Flowering plant
    D. Non flowering

21.

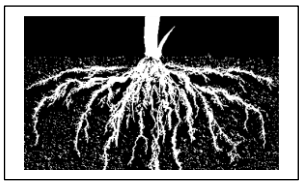

Which plant has the type of roots shown below

    A. maize
    B. Bean
    C. Pig weed
    D. Sodom apple

22. Cabbage and onions store food in the
    A. Leaves
    B. Stems
    C. Roots
    D. tap

23. Which one is a cash crop
    A. Maize
    B. fruit
    C. Tea
    D. wheat

24.

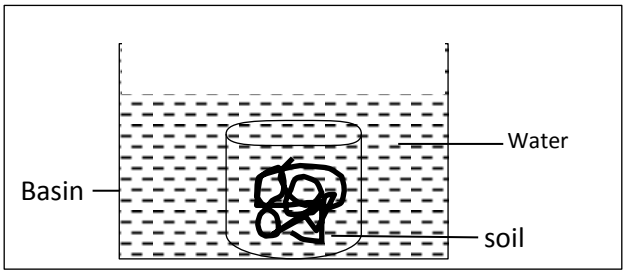

Pupils carried the following activities

After some time the water went down in the basin because
    A. Soil has animals
    C. Soil has organic matter
    D. Soil has air
    E. Soil has water

25. The feeling of soil between fingers is called
    A. Capillary
    B. Textures
    C. Drainage
    D. Retention

26. Which soil is good in capillarity
    A. Clay
    B. Sand
    C. Loam
    D. Stoney Dam
27. Which food has energy
    A. Beans
    B. meat
    C. mango
    D. honey
28. Fibre helps in
    A. Minerals
    B. Digestion of food
    C. Removing undigested food
    D. Giving carbohydrates

29. Kwarshorkor is caused by lack of ___
    A. Mineral
    B. protein
    C. carbohydrates
    D. vitamin
30. Pupils ate beans, maize and _____ to make the food balanced diet
    A. Meat
    B. Rice
    C. Orange
    D. egg
31. Which one is NOT a tool maintenance practice
    A. Cleaning tools
    B. Ssafe keeping
    C. proper use
    D. oiling

32. which maintannce practice prevents accidents
    A. Oiling
    B. Shapening
    C. Proper use
    D. Cleaning
    E.
33. Beam balance measures
    A. Mass
    B. temperature
    C. pressure
    D. Rainfall

34.

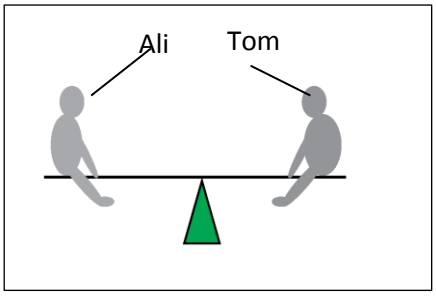

Pupils balance on a see-saw as shown below

Which sentence is true
    A. Ali is heavier than Tom
    B. Tom is heavier than Ali
    C. Tom and Ali have same mass
    D. Ali is lighter than Tom

35. Using water for enjoyment is
    A. Industrial
    B. domestic
    C. recreational
    D. Farm
36. Which one will damage ears
    A. Noise
    B. light
    C. Heat
    D. soft music
37. Water in an industry is stored in
    A. Tank
    B. Dam
    C. Drum
    D. Pots
38. The best way of transporting water in town is
    A. Jericans
    B. Animals
    C. Tankers
    D. Pipes

39. Which one is a natural way of lighting a house
    A. Candle
    B. Windows
    C. Lamp
    D. Fire

40. Which one is a use of light
    A. Warming
    B. Cooking
    C. Ironing
    D. Seeing

41.

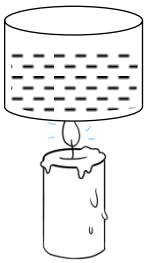

The demonstration of heat transfer is

    A. Radiation
    B. Convection
    C. Conduction
    D. Expansion

42. Which one is NOT an insulator
    A. Window curtains
    B. Wollen cloths
    C. Handles of a pan
    D. Sufuria

43. Which one is an importance of lighting the house
    A. Warm ourselves
    B. Discourage pests
    C. Help cooking
    D. Maintain colour

44. Which special sound means **give way**
    A. Hooting
    B. Bell
    C. Siren
    D. Screams

45. Sound travels in
    A. Straight line
    B. All direction
    C. In a vacuum
    D. In solids only

46. Loudness and softeness of sound is changed by
    A. Size
    B. volume
    C. Shape
    D. force

47. Pressure in liquids increase by
    A. Volume
    B. container
    C. depth
    D. liquid

48. Which state of matter has definite volume
    A. Solid and gases
    B. Liquid only
    C. Solid and liquid s
    D. Liquid and gases

49.

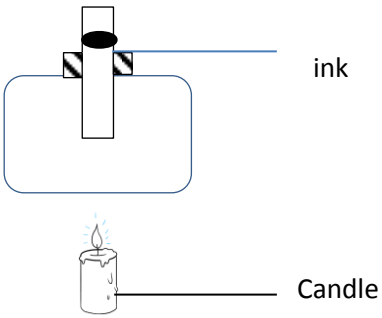

Pupils heated the bottle

    Where will the ink move
    A. Up
    B. Down
    C. up and down
    D. remain at same place

50. Which list has solid s only
    A. Water and sand
    B. Sand and floor
    C. Water and milk
    D. Vapour and steam